TEACHERS FORUM ®

Vacation Activity Book

Class 3

A bridge to class 4

Dear children,

The long awaited summer vacation is here. Summer is a time to relax, to be productive and to get ahead. As important as it is to rest and enjoy, it is also important to continue to learn. Strike a balance between work and play and allow yourself to grow in the process. You can spend your time as you wish but make sure that along with enjoying and relaxing make this summer a time to learn new things exploring the opportunities available.

To enhance your learning we have planned enjoyable activities to keep your skills sharp and concepts clear. It will surely enhance your learning process.

Relax, enjoy and have lots of fun.

Prepared by a group of Experienced Teachers

Complete the questions words in the box :

Why	When	What	Where	How long

1. _____ does it take to cross the Atlantic Ocean by ship?
2. _____ are you wearing a coat?
3. _____ is the bus station?
4. _____ did they leave early?
5. _____ does your father work?
6. _____ time do they start work?
7. _____ has she lived in Canada?
8. _____ are the children doing?
9. _____ do you go to India?
10. _____ did I put the key?

Fill in the blanks using 'A', 'An' or 'The' as required :

1. What is _____ time ?
2. _____ apple _____ day keeps _____ doctor away.
3. Nina picked up _____ pen to write _____ letter.
4. . He is _____ honest man.
5. Camel is _____ useful animal.
6. He came _____ hour late.
7. We went to see _____ Taj Mahal.
8. _____ earth revolves round _____ sun.

Fill in the blanks using > or < :

(a) 1762 ☐ 1726

(b) 8990 ☐ 8991

(c) 2089 ☐ 2980

(d) 1675 ☐ 1765

(e) 6354 ☐ 3456

(f) 8670 ☐ 6870

Encircle the largest number :

(a) 4621, 6421, 2461, 1646

(b) 8676, 8766, 8667, 7886

(c) 5493, 4935, 5943, 5439

(d) 9083, 9038, 9099, 9008

(e) 6541, 6451, 6145, 6514

(f) 7909, 9079, 9097, 7990

Encircle the smallest number :

(a) 1802, 2081, 1208, 1218

(b) 7840, 4087, 4078, 478

(c) 3095, 3059, 3950, 3590

(d) 6056, 6156, 1565, 1651

(e) 2340, 2430, 2304, 2403

(f) 1975, 1976, 1974, 1970

Write the greatest and the smallest 4 – digit number using the given digits:

Digits	Greatest number	Smallest number
8, 0, 3, 9		
1, 9, 4, 3		
8, 4, 6, 1		
3, 4, 8, 1		
1, 6, 8, 0		
3, 3, 9, 6		

Convert into Centimetres :

(1) 5 m (2) 8 m (3) 10 m

(4) 25 m (5) 1 m (6) 15 m

Convert into grams :

(1) 6 kg (2) 8 kg (3) 12 kg

(4) 15 kg (5) 23 kg (6) 45 kg

Convert into milliliters :

(1) 5 ℓ (2) 15 ℓ (3) 20 ℓ

Write the time as a.m. or p.m :

1. 8:20 in the morning : _____
2. 9:00 at night : _____
3. 12:30 after noon : _____
4. 5:45 in the evening : _____
5. 4:05 after mid night : _____
6. 10:40 before noon : _____
7. 1 o'clock after mid night : _____
8. 7:15 in the evening : _____
9. 11:00 at night : _____
10. 1:35 after noon : _____

Find the place value of underlined digit :

1. 6, 0<u>8</u>9 = 8 x 10 = 80
2. 1, 09<u>9</u> = _____
3. 9, <u>5</u>20 = _____
4. <u>8</u>, 602 = _____
5. 19<u>8</u>, 752 = _____

Fill in the blanks :

1. 5,468 = 5 thousands, 4 hundreds, 6 tens, 8 ones.
2. 12,452 = ____ thousands, ____ hundreds, ____ tens, ____ ones.
3. 2,307 = ____ thousands, ____hundreds, ____ tens, ____ ones.
4. 6,789 = ____ thousands, ____ hundreds, ____ tens, ____ ones.
5. 8,980 = ____ thousands, ____ hundreds, ____ tens, ____ ones.

Write the Numbers in Standard Form :

1. 6000 + 500 + 30 + 9 = 6539
2. 2000 + 200 + 4 = _____
3. 5000 + 4 = _____
4. 4000 + 400 + 20 + 1 = _____
5. 5000 + 5 = _____
6. 2 thousands + 5 tens + 9 ones = _____
7. 7 hundreds + 4 tens + 2 ones = _____
8. 1 thousands + 2 hundred + 3 tens + 2 ones = _____

Colour the figures to show the given fraction :

(a)

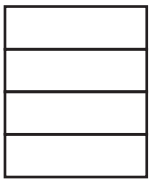

$\frac{1}{4}$

(b)

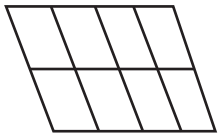

$\frac{3}{8}$

(c)

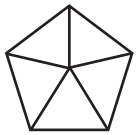

$\frac{2}{5}$

(d)

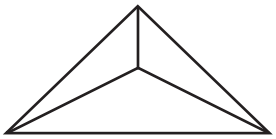

$\frac{1}{3}$

(e)

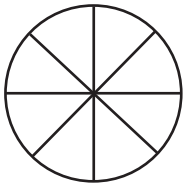

$\frac{4}{8}$

(f)

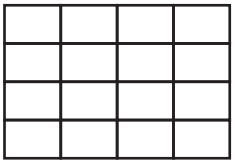

$\frac{12}{16}$

Underline the correct answer :

1. The television was invented by (Marconi / John Logie Baird)

2. We use (STD/ISD) to talk to people living in other states of our country.

3. If we want to send a message even more quickly than a telegram, we use (letter / telephone)

4.. We use (STD/ISD) to talk to people living in other countries.

Name the following :

1. Any two means of individual communication.

(a) _____ (b) _____

2. Any two means of mass communication.

(a) _____ (b) _____