TEACHERS FORUM ®

Vacation Activity Book

Class 5

A bridge to class 6

Dear children,

The long awaited summer vacation is here. Summer is a time to relax, to be productive and to get ahead. As important as it is to rest and enjoy, it is also important to continue to learn. Strike a balance between work and play and allow yourself to grow in the process. You can spend your time as you wish but make sure that along with enjoying and relaxing make this summer a time to learn new things exploring the opportunities available.

To enhance your learning we have planned enjoyable activities to keep your skills sharp and concepts clear. It will surely enhance your learning process.

Relax, enjoy and have lots of fun.

Prepared by a group of Experienced Teachers

Join each pair of sentences using the conjunctions given below :

(and, but, because, otherwise, although, till, since, so, unless, if)

1. Vijay is tall. Vijay is strong.

_____

2. He is intelligent. He is lazy.

_____

3. He failed. He did not study.

_____

4. Work hard. You will not pass.

_____

5. He is old. He is active.

_____

6. Don't go. I tell you.

_____

7. She is weak. She cannot do hard work.

_____

8. He did not run fast. He lost the race.

_____

9. You study. You will not pass.

_____

10. You talk. I will write your name.

_____

Underline the verb and circle the adverb in these sentences :

1. He stopped and listened carefully.
2. She wrote neatly.
3. They shouted loudly.
4. He quickly jumped off the tree.

Find the H.C.F of the following set of numbers :

No	Set of Numbers	HCF
1	12 and 20	
2	13 and 65	
3	36 and 18	
4	12 and 21	
5	24 and 96	

Mark the prime numbers :

51	52	53	54	55
56	57	58	59	60
61	62	63	64	65

Find the LCM of the following numbers :

1. 3 and 4
2. 2 and 5
3. 2 and 6
4. 3 and 5
5. 8 and 6

Find the product :

1. 6011
   × 2
   ------
2. 8327
   × 3
   ------
3. 3237
   × 7
   ------
4. 7602
   × 5
   -----
5. 1080
   × 4
   ------
6. 8608
   × 3
   ------
7. 4831
   × 9
   ------
8. 3738
   × 2

Complete the Puzzle

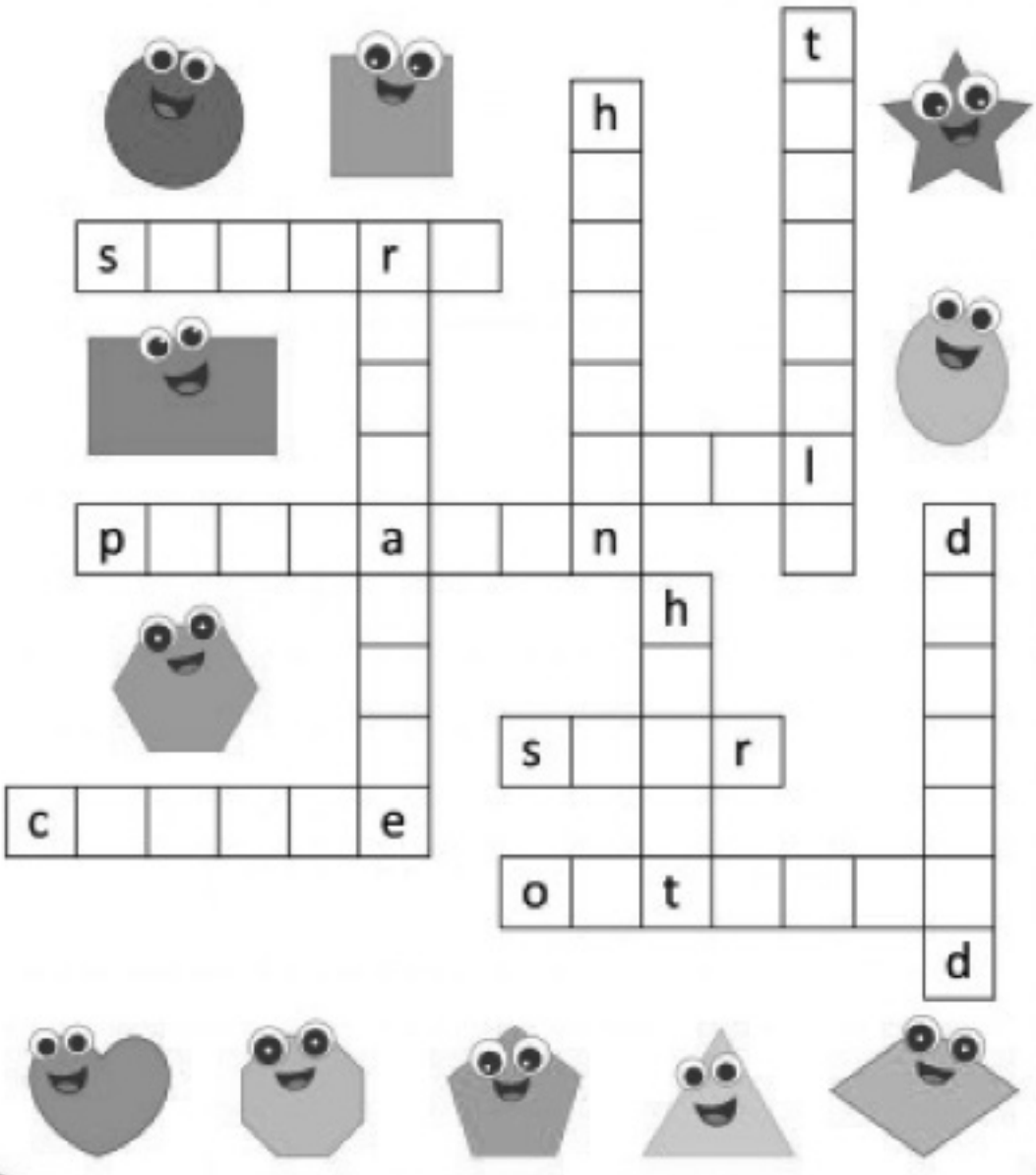

Write the shape names and complete the puzzle

Identify the missing angle in each set of complementary angles :

1.

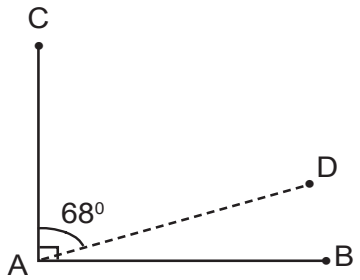

2.

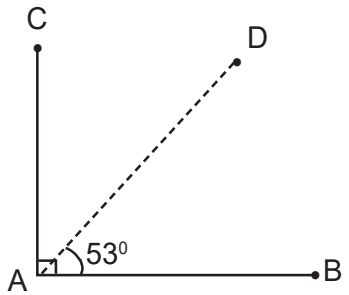

3.

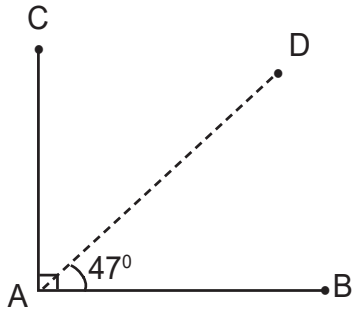

4.

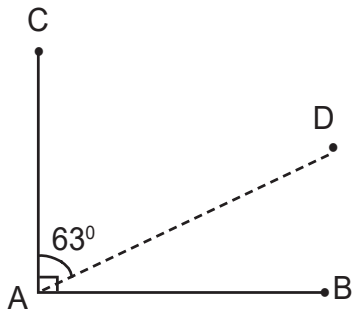

5.

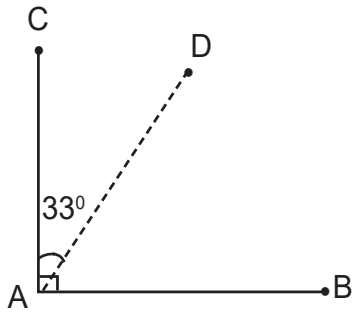

6.

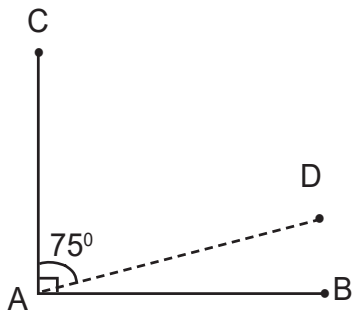

Classify each triangle using its side properties :

1.

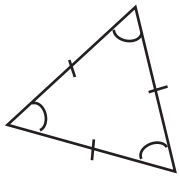

2.

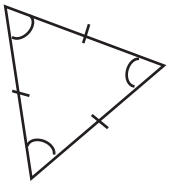

3.

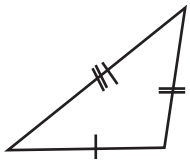

4.

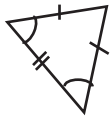

5.

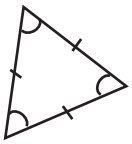

6.

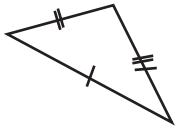

Match the Following :

(1)	Indian Independence Act	(a)	1946
(2)	Cabinet Mission	(b)	1757
(3)	Chauri Chaura massacre	(c)	1947
(4)	Battle of Plassey	(d)	1919
(5)	Montagu-Chelmsford Reforms	(e)	1922

Identify the Freedom Fighters : (Find out with the help of elders)

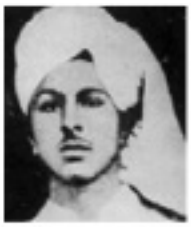

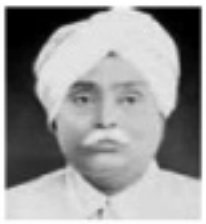

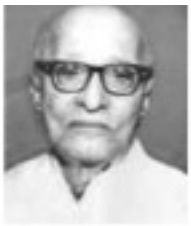

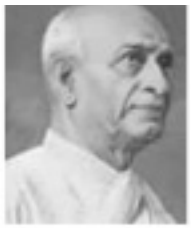

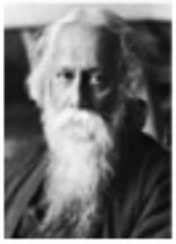

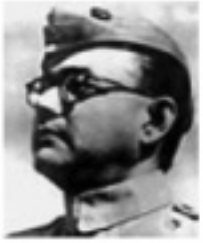

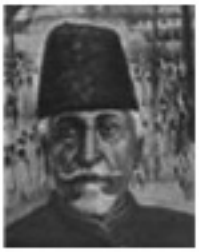

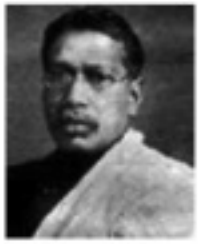

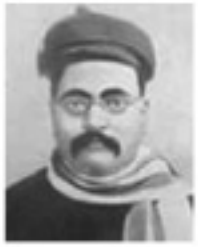

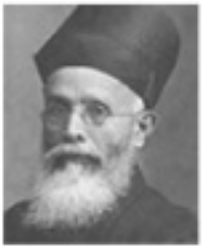

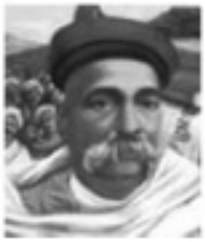

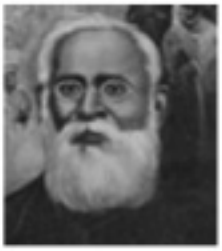

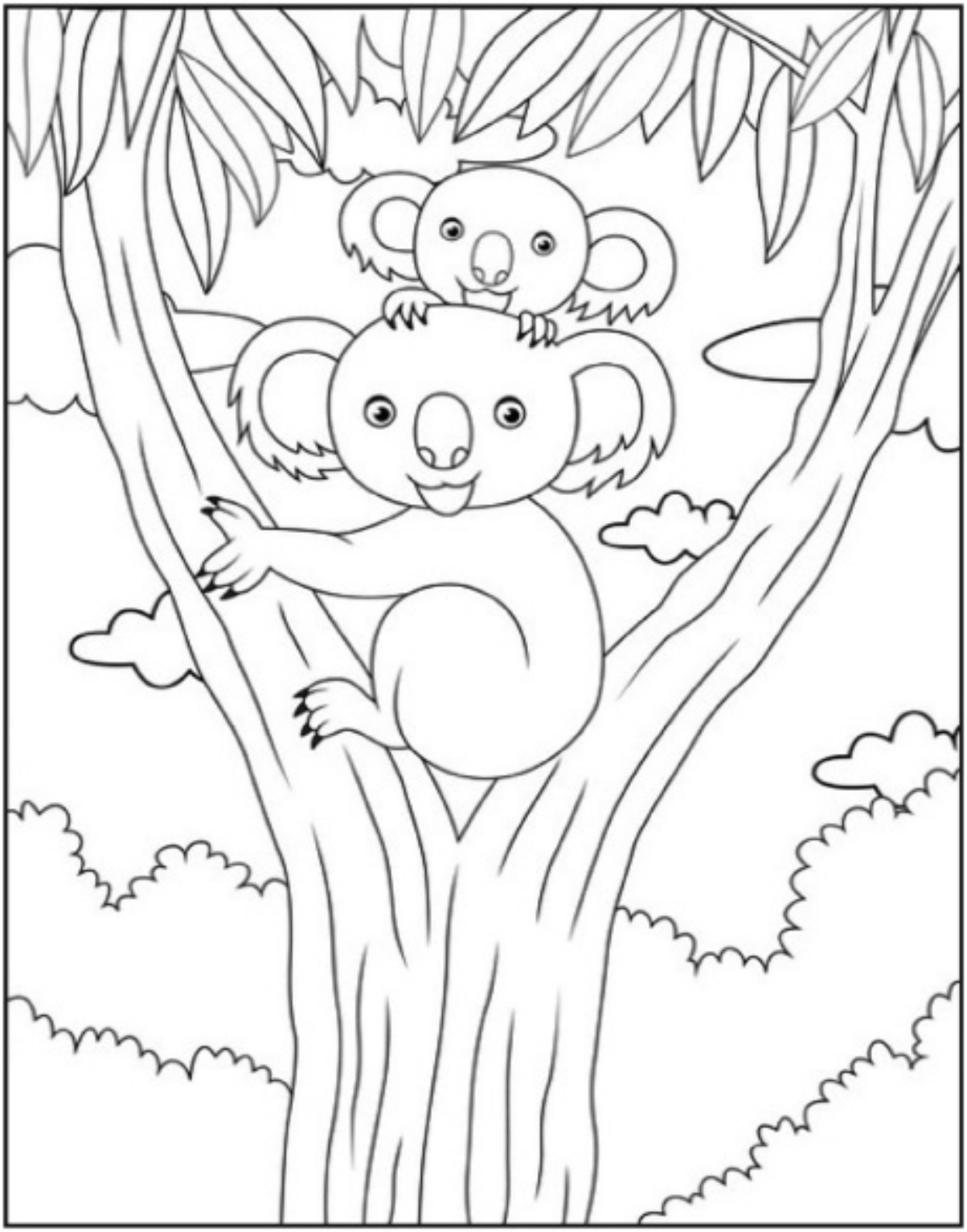

Colour me :